Plnenie nádob

funThink
Enhancing functional thinking
from primary to upper secondary school

Tento materiál poskytol tím FunThink, zodpovedná inštitúcia:
Ludwigsburg University of Education

Ak nie je uvedené inak, toto dielo a jeho obsah podliehajú licencii Creative Commons (CC BY-SA 4.0).
Neplatí to pre logá fondov a CC ikón/ modulov ikón.

Plnenie nádob

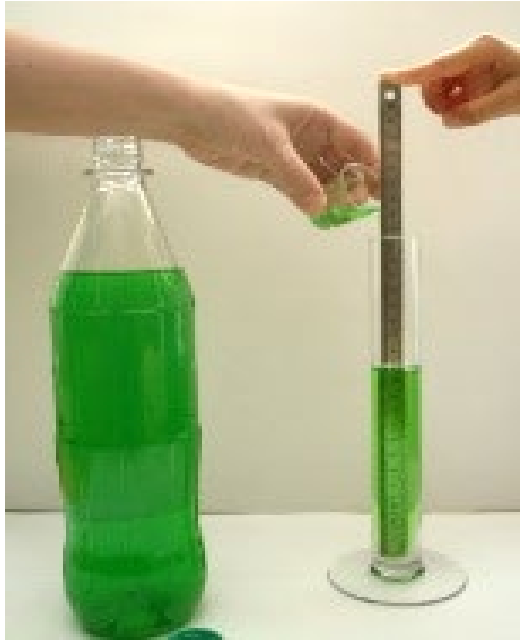

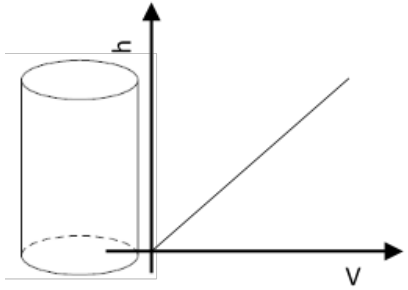

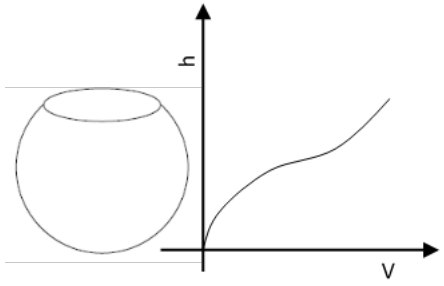

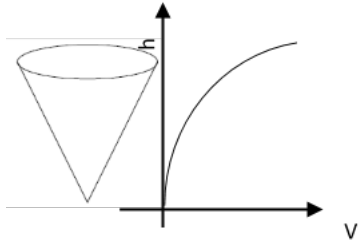

Ktorý graf patrí ku ktorej nádobe?

funthink
Enhancing functional thinking
from primary to upper secondary school

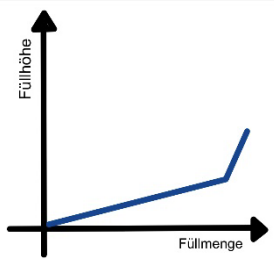

(A)

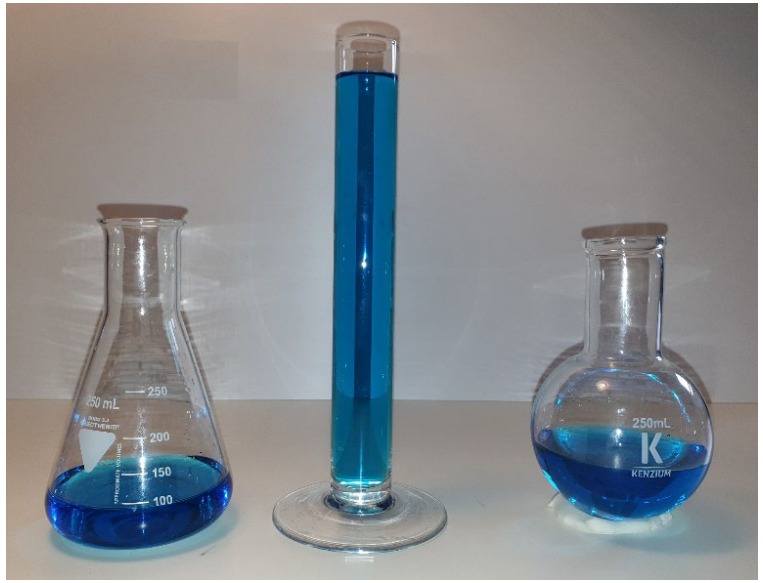

1 2 3

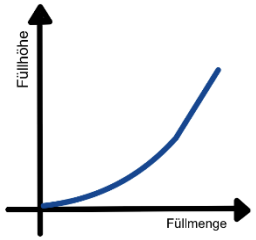

(E)

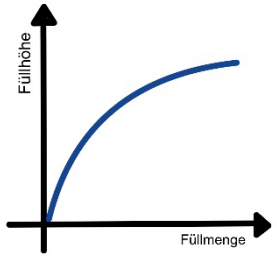

(D)

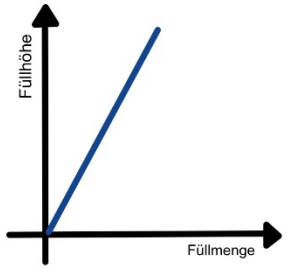

(B)

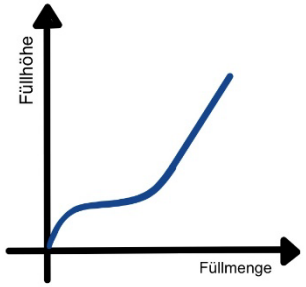

(C)

Zadanie 1

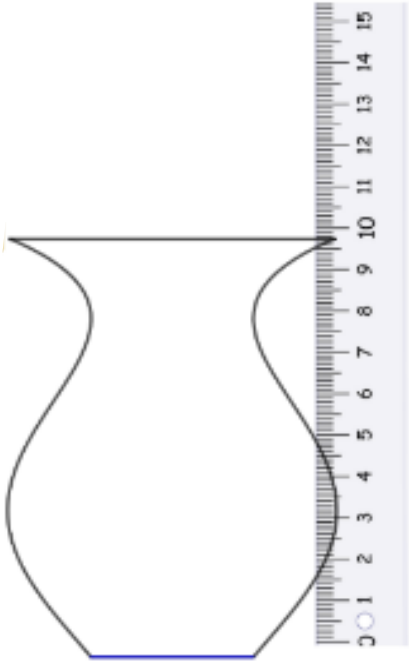

Verzia A

Zadanie 2

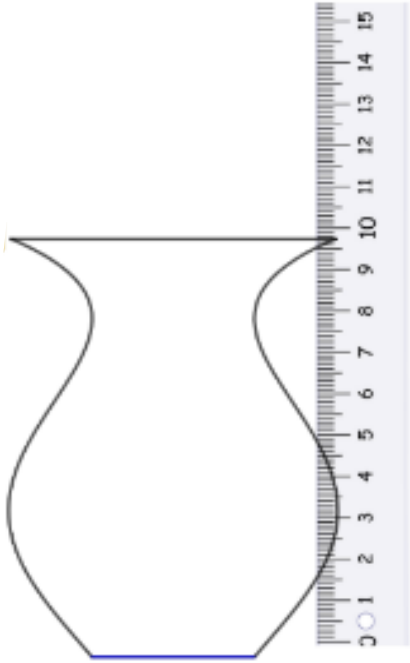

Verzia C

Výskumné zistenie "Plnenie nádob"

funthink
Enhancing functional thinking
from primary to upper secondary school

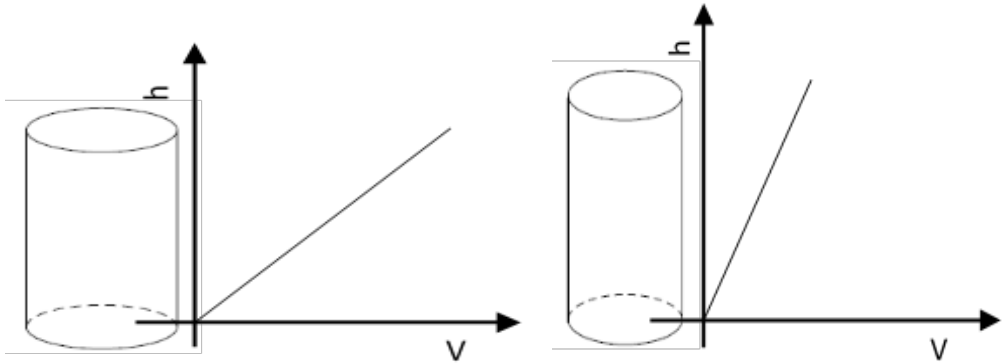

Nádoby a príslušné grafy

Zistenie:

S rastúcou šírkou nádoby,

sa nádoba naplní ___**pomalšie**___ a

rýchlosť rastu v zodpovedajúcom grafe

___**klesá**___.

Ak sa zmení tvar nádoby, zmení sa aj

graf.

Výskumné zistenie "Plnenie nádob"

funthink
Enhancing functional thinking
from primary to upper secondary school

Zistenie:

Čím rýchlejšie sa mení hladina náplne,

tým je nádoba v tejto oblasti

užšia.

A rýchlosť rastu v zodpovedajúcom

grafe **rastie**.

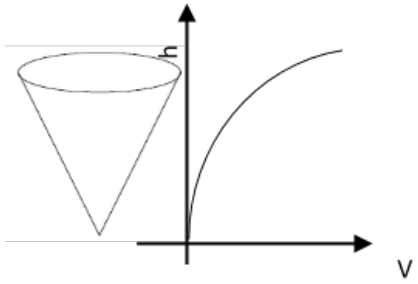

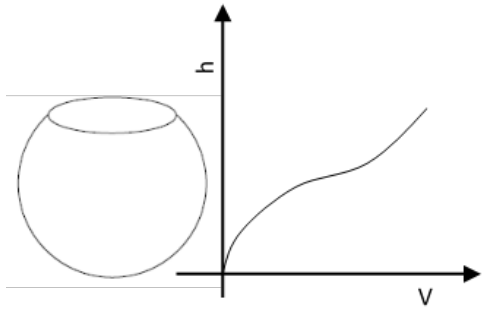

Nádoby a príslušné grafy

Ktorý graf patrí ku ktorej nádobe?

funThink
Enhancing functional thinking
from primary to upper secondary school

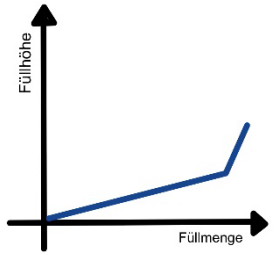

(A)

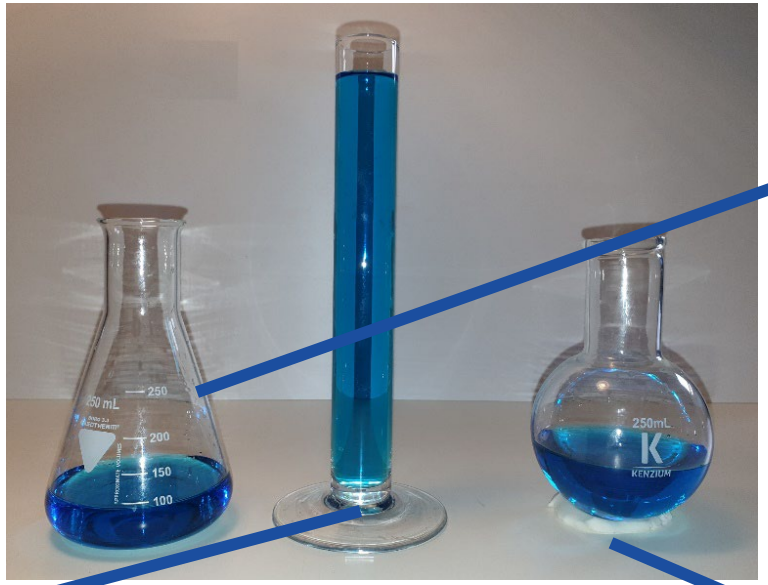

1 2 3

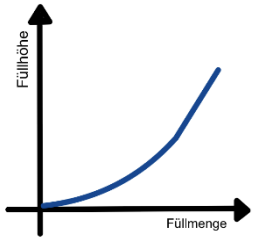

(E)

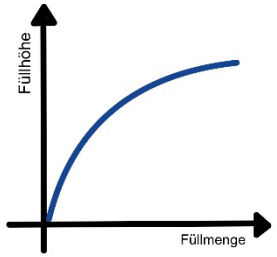

(D)

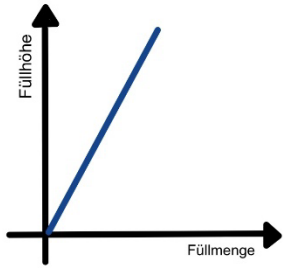

(B)

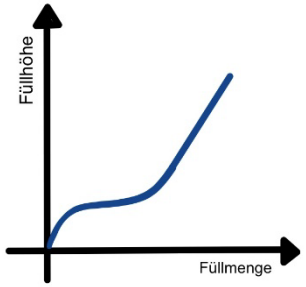

(C)

A. Voda sa do bazéna napúšťa rovnomernou rýchlosťou. Ktorý z uvedených grafov tomu zodpove

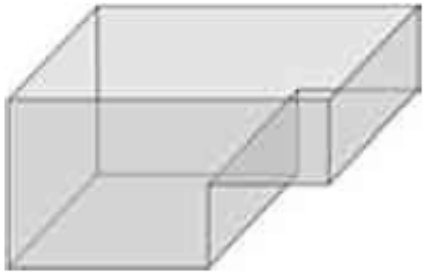

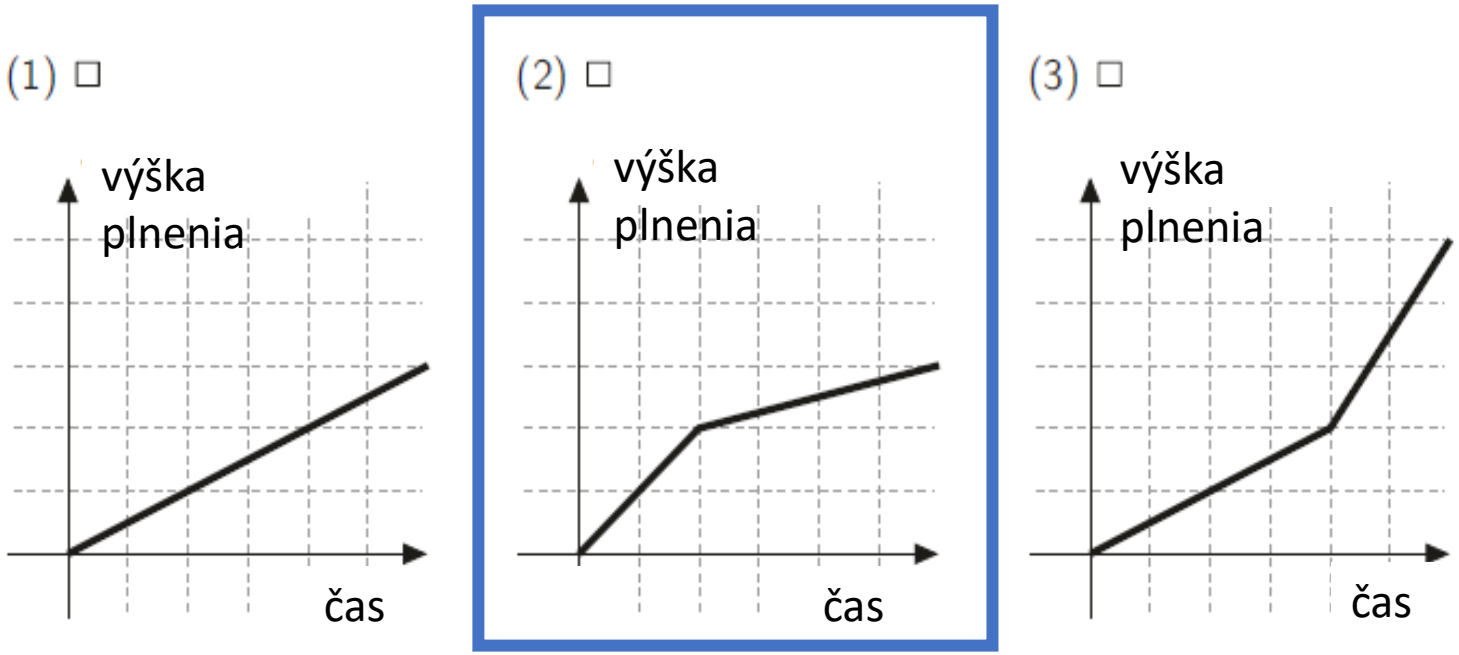

Barzel, B., Glade, M. & Klinger, M. (2021). Algebra und Funktionen. Springer Berlin Heidelberg. https://doi.org/10.1007/978-3-662-61393-1

B. Ktorý graf patrí ku ktorej nádobe?

funthink
Enhancing functional thinking
from primary to upper secondary school

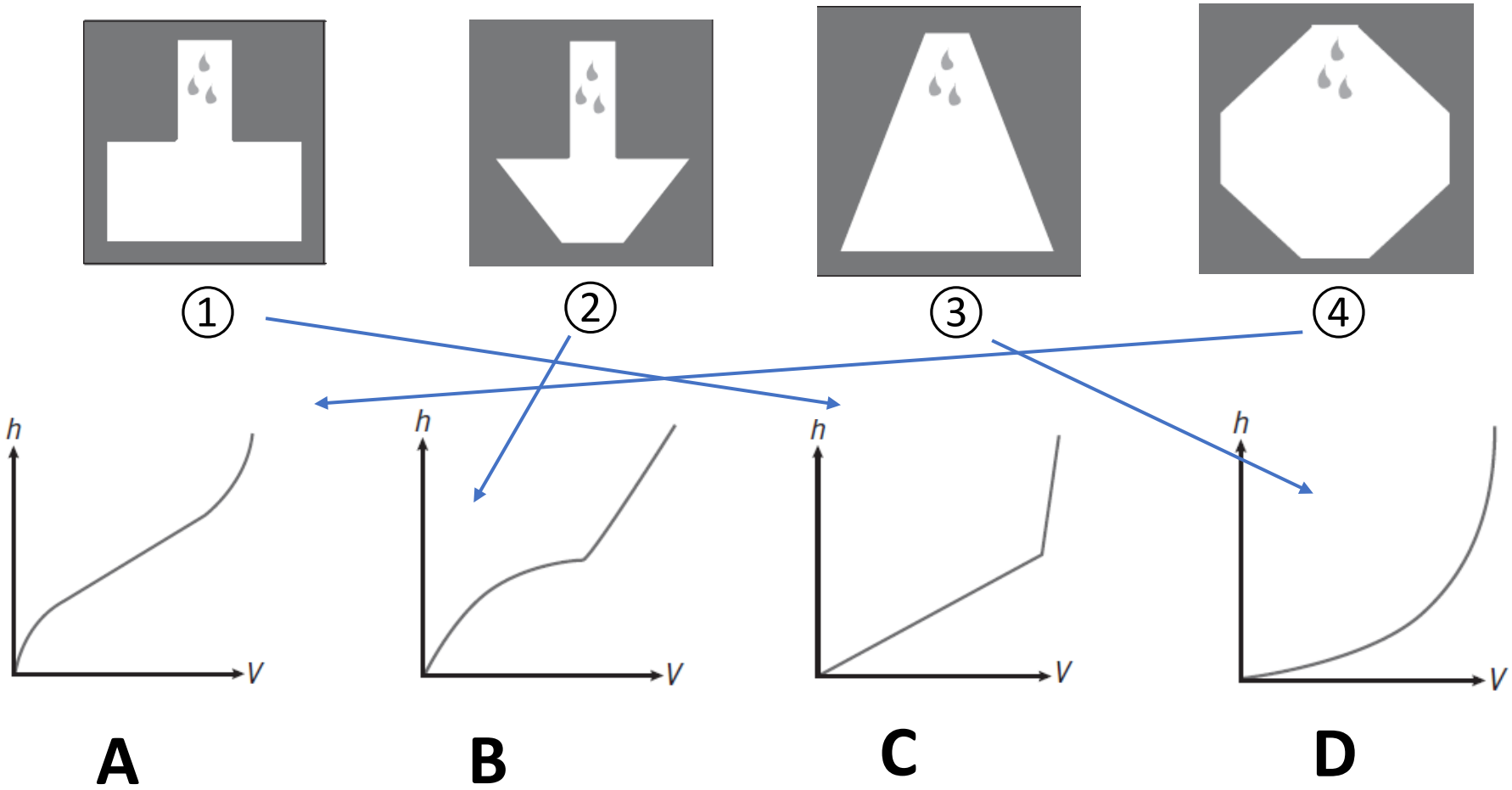

Kempf, H. (2015). Füllgraphenmemory: Eine Spielidee zur Untersuchung funktionaler Zusammenhänge. Mathematik 5-10(30), 28-29.

Co-funded by the Erasmus+ Programme of the European Union

The European Commission's support for the production of this publication does not constitute an endorsement of the contents, which reflect the views only of the authors, and the Commission cannot be held responsible for any use which may be made of the information contained therein.